Name _____ Class _____ Date _____

Practice 5-4

Example Exercises

Example 1

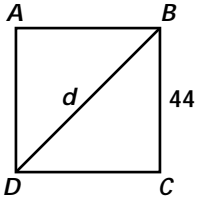

***ABCD* is a square. Find *d* to the nearest:**

1. whole number
2. tenth
3. hundredth

Find the value of *x* to the nearest tenth.

4.

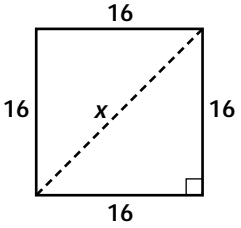

5.

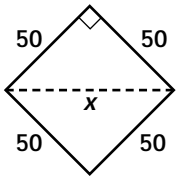

6.

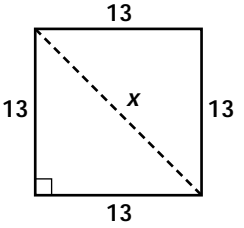

Example 2

Find the value of each variable. Leave your answer in simplest radical form.

7.

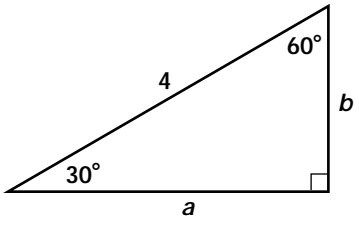

8.

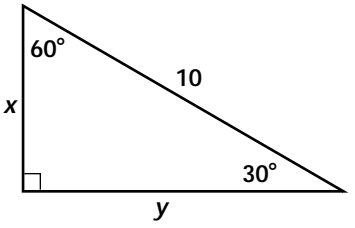

9.

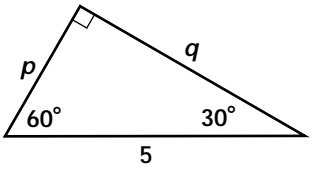

10.

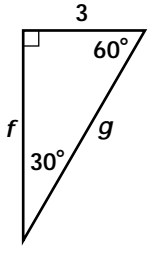

11.

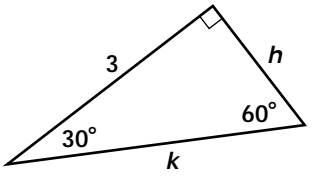

12.

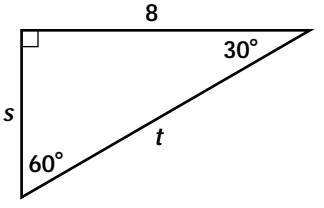

Example 3

Find the area of each rhombus. Round your answer to the nearest square inch.

13.

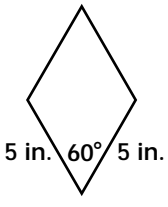

14.

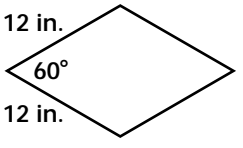

15.

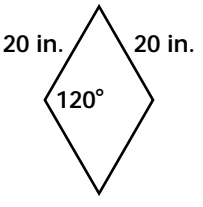

© Prentice-Hall, Inc.