Name _____ Class _____ Date _____

Practice 10-2

Example Exercises

Example 1

Explain why the triangles are similar. Write a similarity statement.

1. 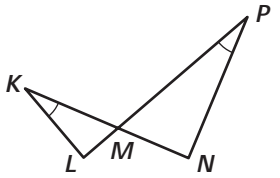

2. 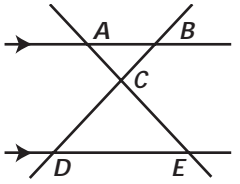

3. 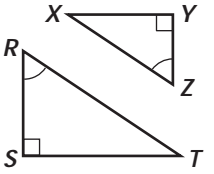

Example 2

Use similar triangles to solve for *x*.

4. 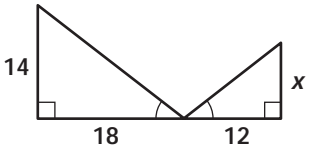

5. 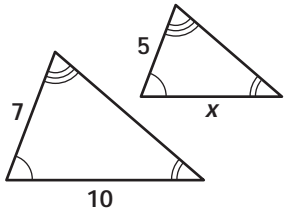

6. 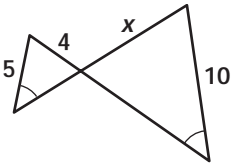

7. 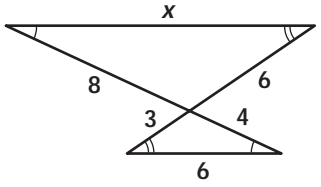

8. 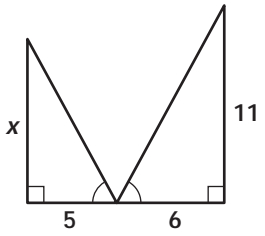

9. 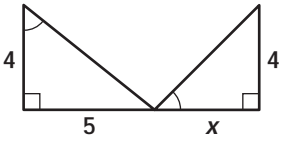

Example 3

Write a similarity statement and explain why the triangles are similar. Then find *x*.

10. 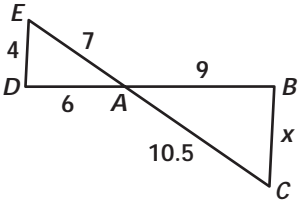

11. 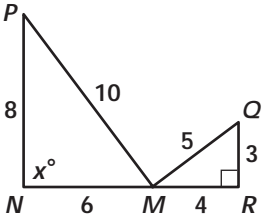

12. 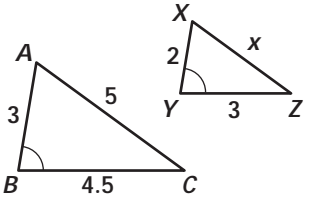

© Prentice-Hall, Inc.