Name _____ Class _____ Date _____

Practice 6-6

Example Exercises

Example 1

Find the surface area of each sphere. Round to the nearest tenth.

1. 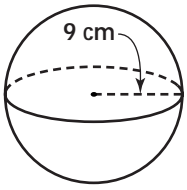

2. 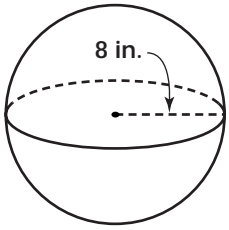

3. 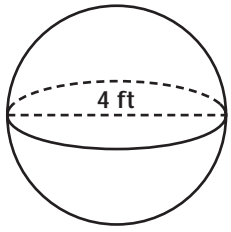

4. 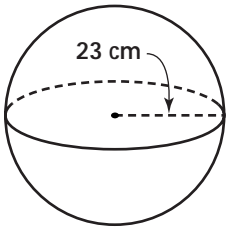

5. 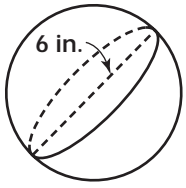

6. 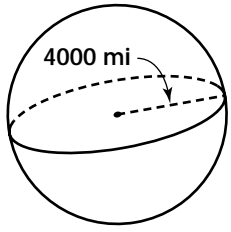

Example 2

Find the volume of each sphere. Round to the nearest tenth.

7. 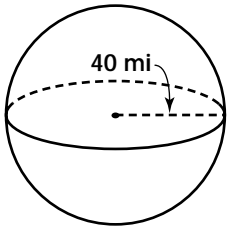

8. 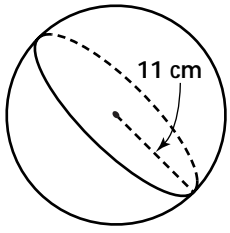

9. 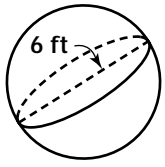

10. 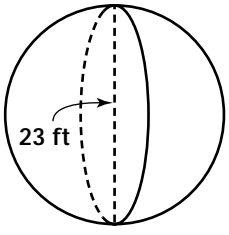

11. 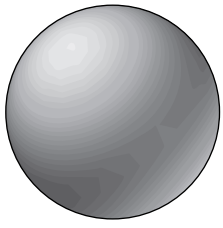

S.A. = 4536 cm^2

12. 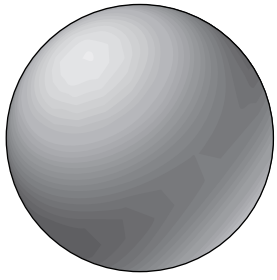

S.A. = 50.27 $in.^2$

© Prentice-Hall, Inc.