Name _____ Class _____ Date _____

Practice 7-1

Example Exercises

Example 1

Classify each pair of angles as alternate interior angles, same-side interior angles, or corresponding angles.

1. 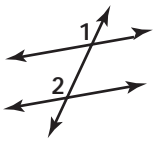

2. 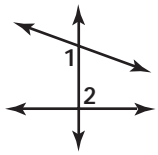

3. 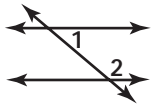

4. 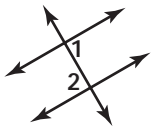

5. 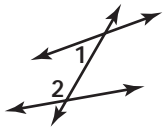

6. 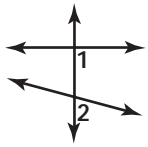

Example 2

Find the value of *x*.

7. 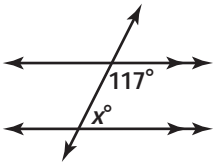

8. 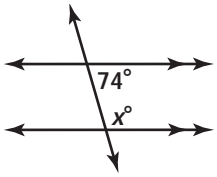

9. 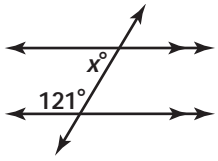

10. 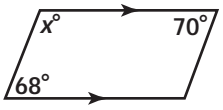

11. 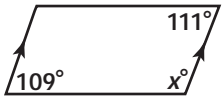

12. 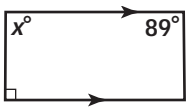

Example 3

Find $m\angle 1$.

13. 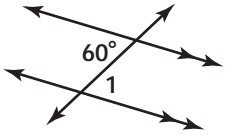

14. 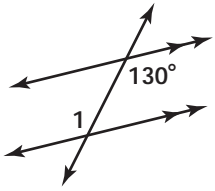

15. 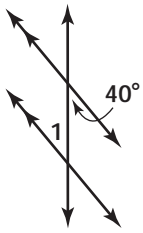

Given $m\angle C$ and $m\widehat{AB}$, find the circumference of each circle or sphere.

16. 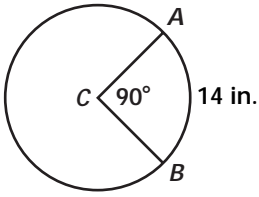

17. 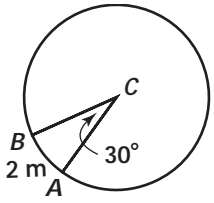

18. 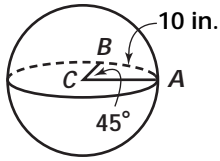

© Prentice-Hall, Inc.