Name _____ Class _____ Date _____

Practice 12-6

Mixed Exercises

Find the value of each variable.

1.
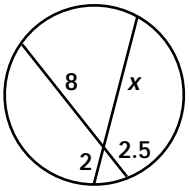

2.
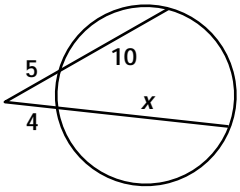

3.
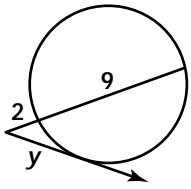

4.
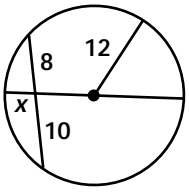

5.
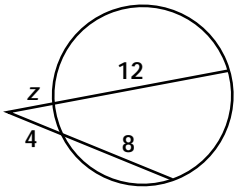

6.
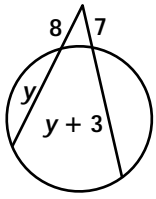

7.
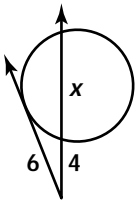

8.
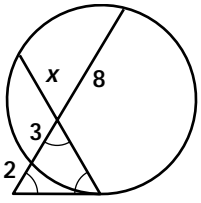

9.
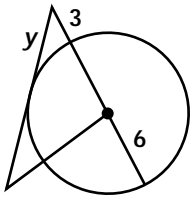

Find the radius of each circle.

10.
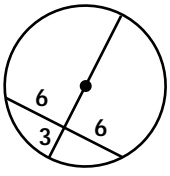

11.
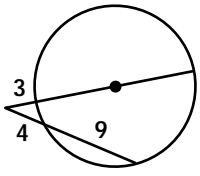

12.
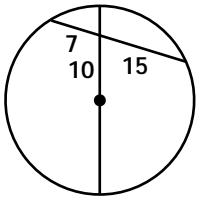

Find the diameter of each circle.

13.
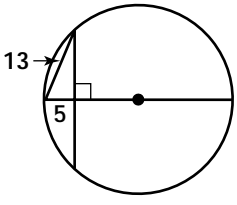

14.
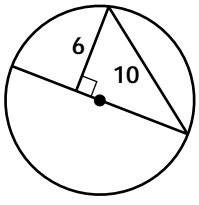

15.
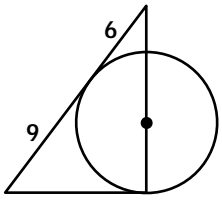

© Prentice-Hall, Inc.