Name _____ Class _____ Date _____

Practice 12-4

Example Exercises

Example 1

Find the values of *x* and *y*.

1. 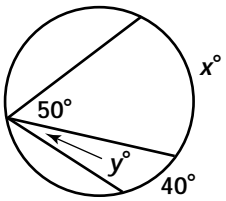

2. 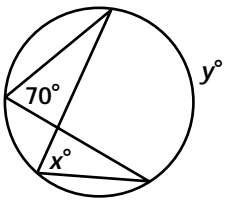

3. 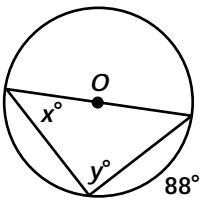

4. 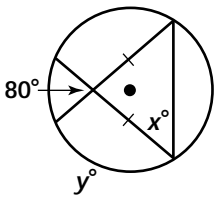

5. 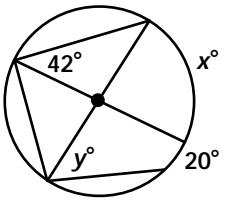

6. 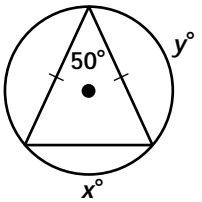

Example 2

For each diagram, indicate a pair of congruent inscribed angles.

7. 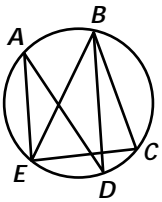

8. 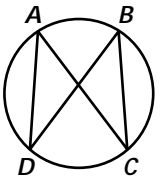

9. 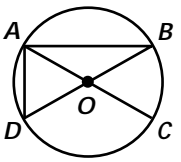

Example 3

Find the values of *x*, *y*, and *z*.

10. 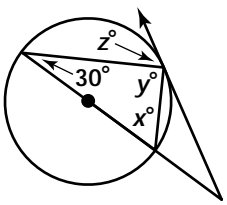

11. 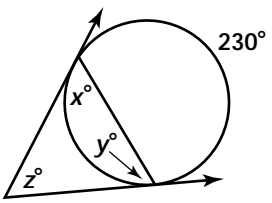

12. 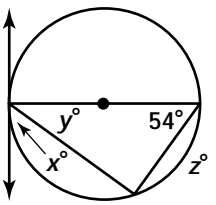

13. 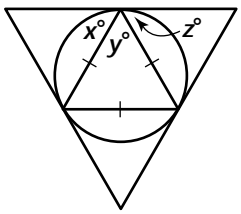

14. 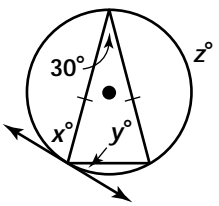

15. 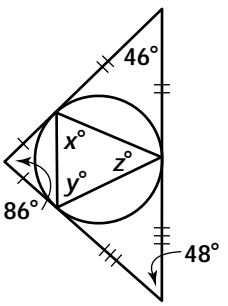

© Prentice-Hall, Inc.