Name _____ Class _____ Date _____

Practice 11-2

Example Exercises

Example 1

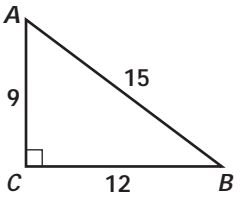

For Exercises 1-4, refer to △*ABC*. Find each ratio.

1. sin *A* 2. cos *A* 3. sin *B* 4. cos *B*

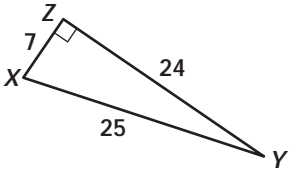

For Exercises 5-8, refer to △*XYZ*. Find each ratio.

5. sin *X* 6. cos *X* 7. sin *Y* 8. cos *Y*

Example 2

Find the value of *x*. Round your answer to the nearest tenth.

9.
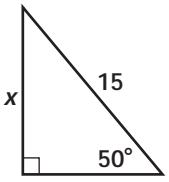

10.
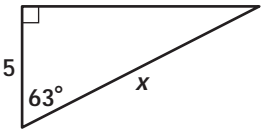

11.
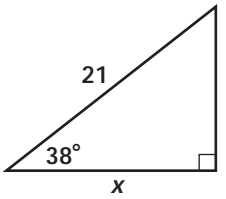

12.
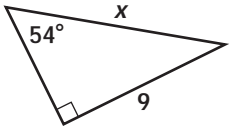

13.
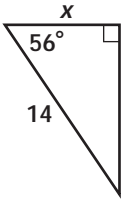

14.
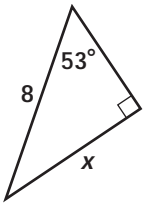

Example 3

Find the value of *x*. Round your answer to the nearest tenth.

15.
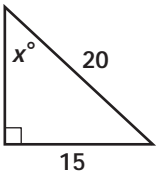

16.
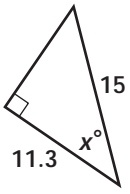

17.
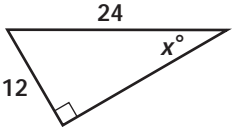

18.
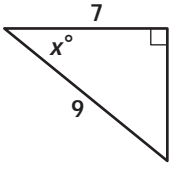

19.
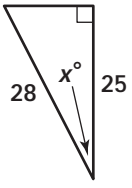

20.
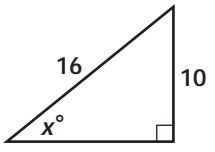

© Prentice-Hall, Inc.