Name _____ Class _____ Date _____

Practice 12-2

Mixed Exercises

Assume that lines that appear to be tangent are tangent. *C* is the center of each circle. Find the value of *x*.

1.
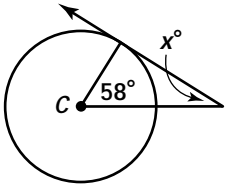

2.
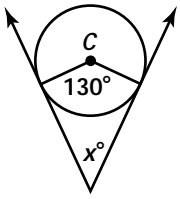

3.
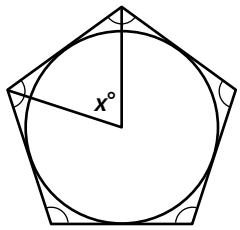

In each diagram, $\overline{AB}$ is tangent to $\odot C$ at *B*. Find the value of *x*.

4.
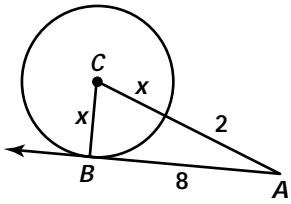

5.
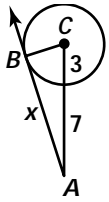

6.
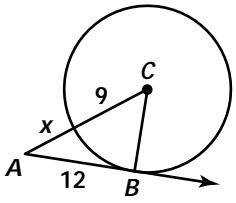

In each diagram, $\overline{ZY}$ is tangent to circles *O* and *P*. Find the value of *x*.

7.
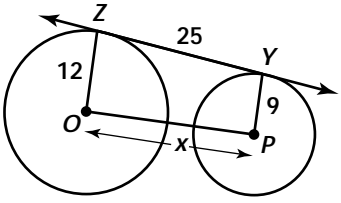

8.
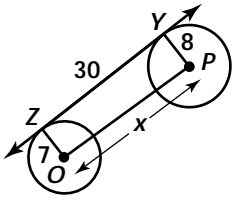

9.
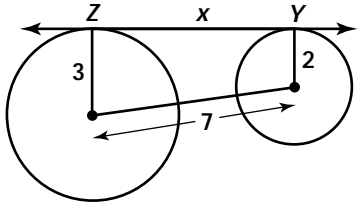

In each diagram, a polygon circumscribes a circle. Find the perimeter of each polygon.

10.
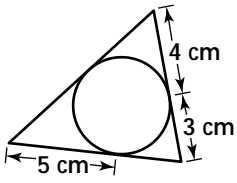

11.
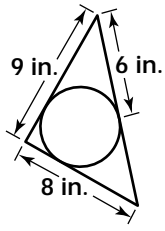

12.
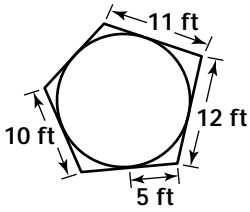

© Prentice-Hall, Inc.