Name _____ Class _____ Date _____

Practice 12-2

Example Exercises

Example 1

In each diagram, $\overline{TP}$ is tangent to $\odot C$ at P. Find the value of x.

1. 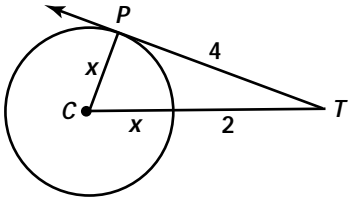

2. 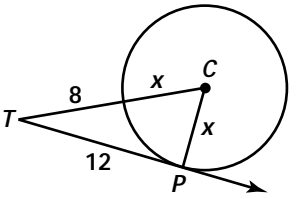

3. 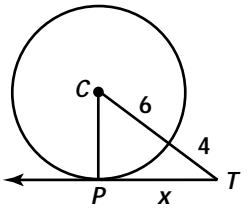

4. 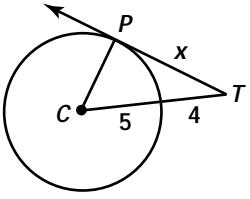

5. 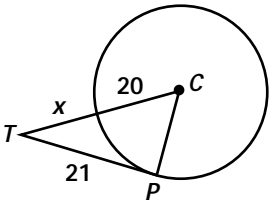

6. 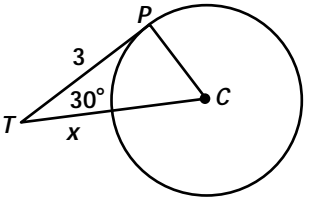

Example 2

In each diagram, $\overline{AB}$ is tangent to circles C and D. Find the value of x.

7. 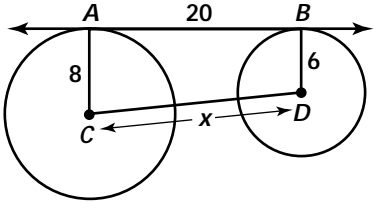

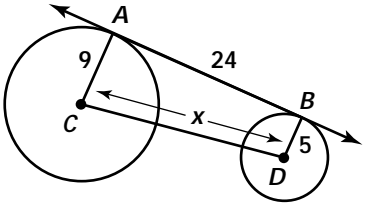

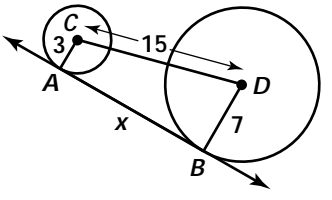

Example 3

In each diagram, a polygon circumscribes a circle. Find the perimeter of each polygon.

10. 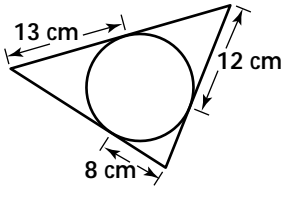

11. 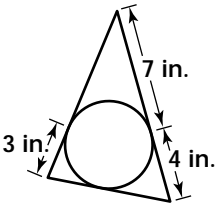

12. 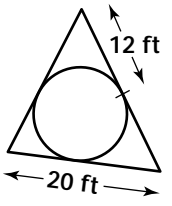

13. 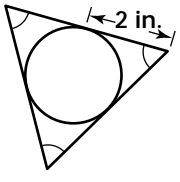

14. 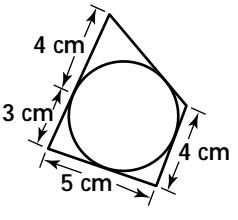

15. 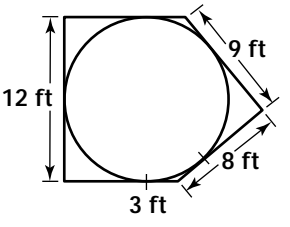

© Prentice-Hall, Inc.