Name _____ Class _____ Date _____

Practice 4-2

Example Exercises

Example 1

Find the values of *x* and *y*.

1. 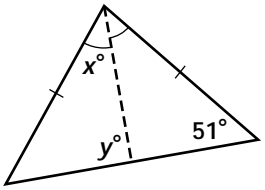

2. 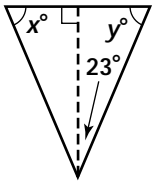

3. 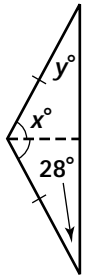

4. 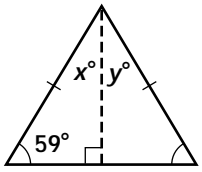

5. 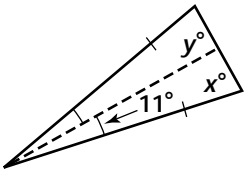

6. 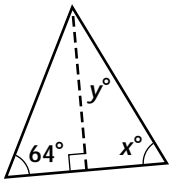

Example 2

Complete each statement. Explain your answers.

7.

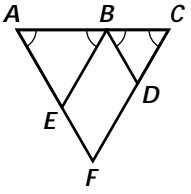

$\overline{AF} \cong$ _____
8. $\overline{CD} \cong$ _____
9. $\overline{BE} \cong$ _____

10.

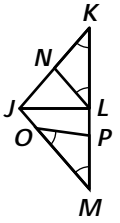

$\overline{JK} \cong$ _____
11. $\overline{PM} \cong$ _____
12. $\overline{NK} \cong$ _____

Example 3

Find the value of *x* in each figure.

13. 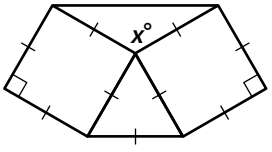

14. 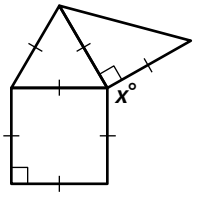

15. 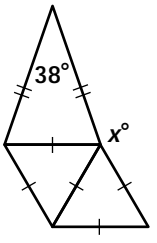

16. 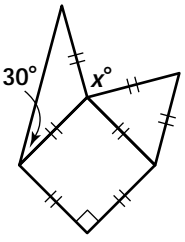

17. 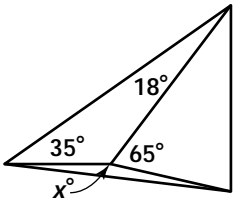

18. 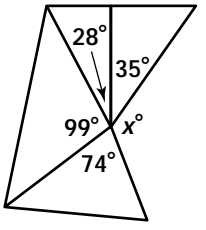

© Prentice-Hall, Inc.