Name _____ Class _____ Date _____

Practice 8-1

Example Exercises

Example 1

Do you have enough information to prove the two triangles congruent? If so write a two-column proof.

1. 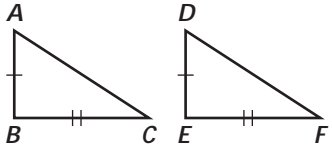

2. 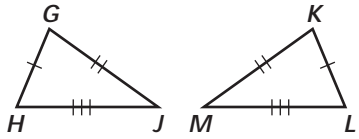

3. 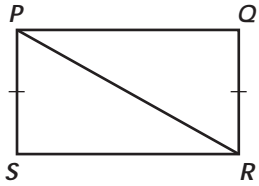

4. 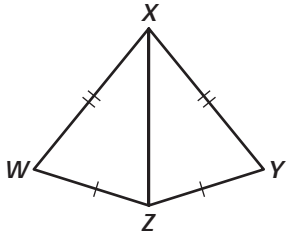

5. 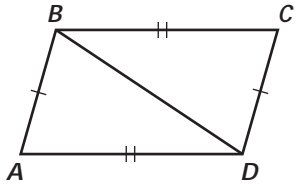

6. 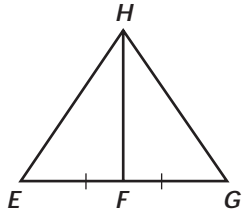

Example 2

From the information given, can you prove the two triangles congruent? Explain.

7. 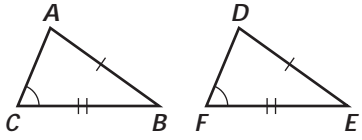

8. 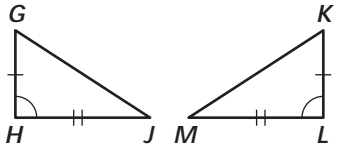

9. 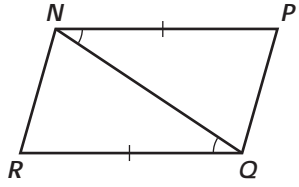

10. 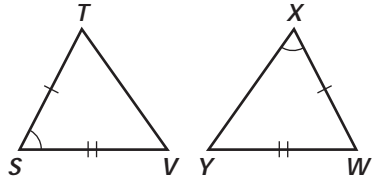

11. 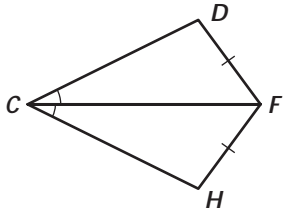

12. 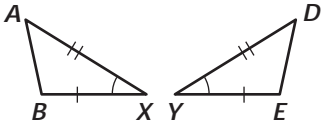

13. 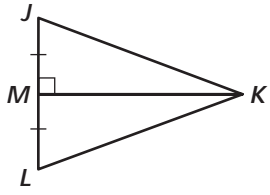

14. 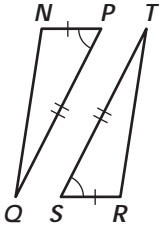

15. 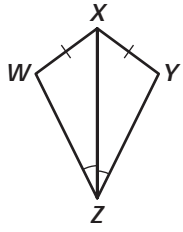

© Prentice-Hall, Inc.