Name _____ Class _____ Date _____

Practice 10-2

Mixed Exercises

Explain why the triangles are similar. Write a similarity statement.

1. 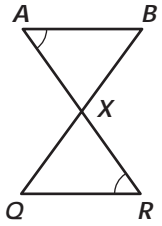

2. 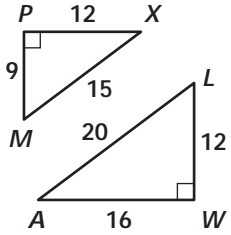

3. 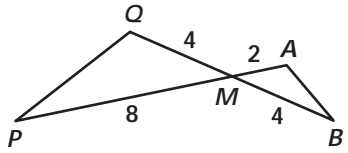

4. 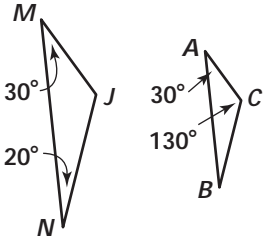

5. 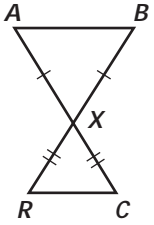

6. 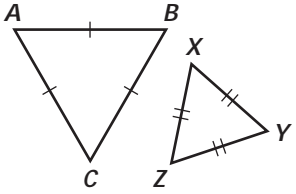

Use similar triangles to solve for *x*.

7. 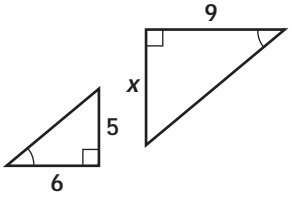

8. 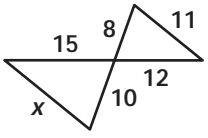

9. 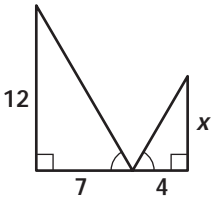

10. 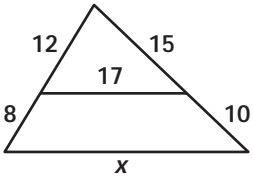

11. 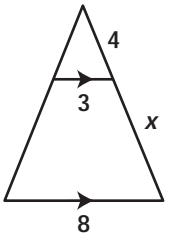

12. 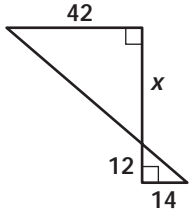

© Prentice-Hall, Inc.